Aufgabe 1:

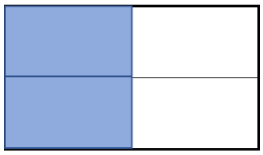

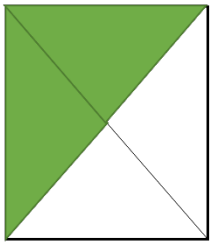

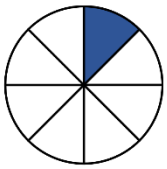

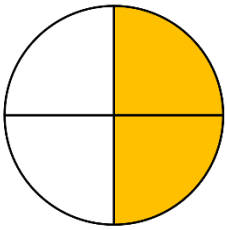

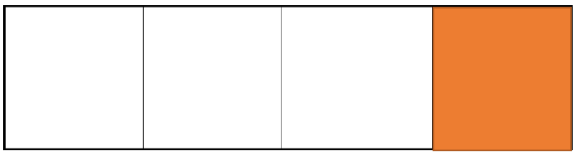

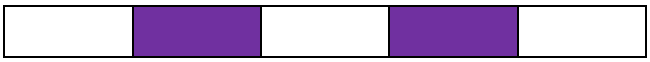

Wie viel Prozent sind bunt gefärbt? Schreibe auf die Linie.

Aufgabe 2: Ergänze die Tabelle.

Abbildung	Prozent	Bruch
	25%	
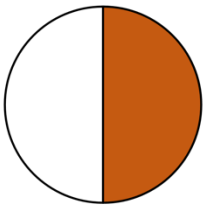	50%	
		$\frac{3}{4}$
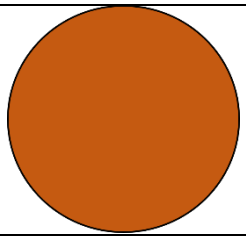		

CC BY SA

Aufgabe 3:

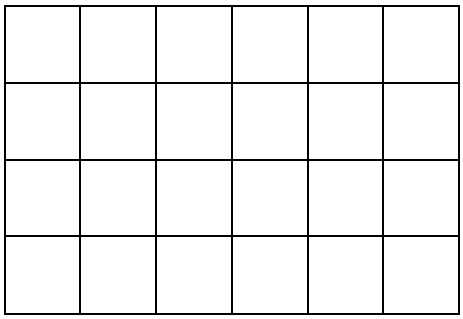

Markiere 50% der Fläche und schreibe den Bruch dazu.

50%

Bruch → _____

CC BY SA